1	6	1	6
2	7	2	7
3	8	3	8
4	9	4	9
5	10	5	10

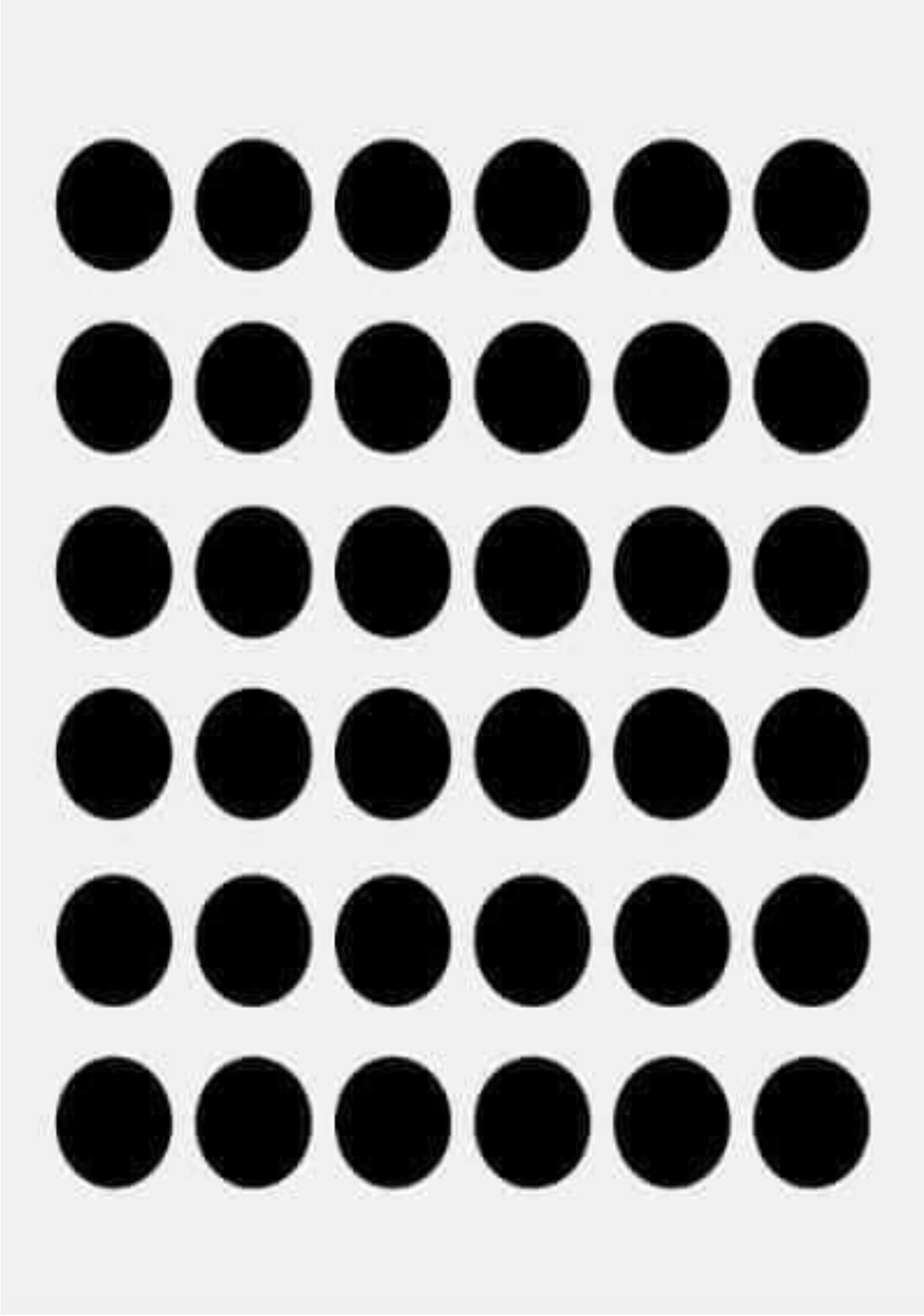

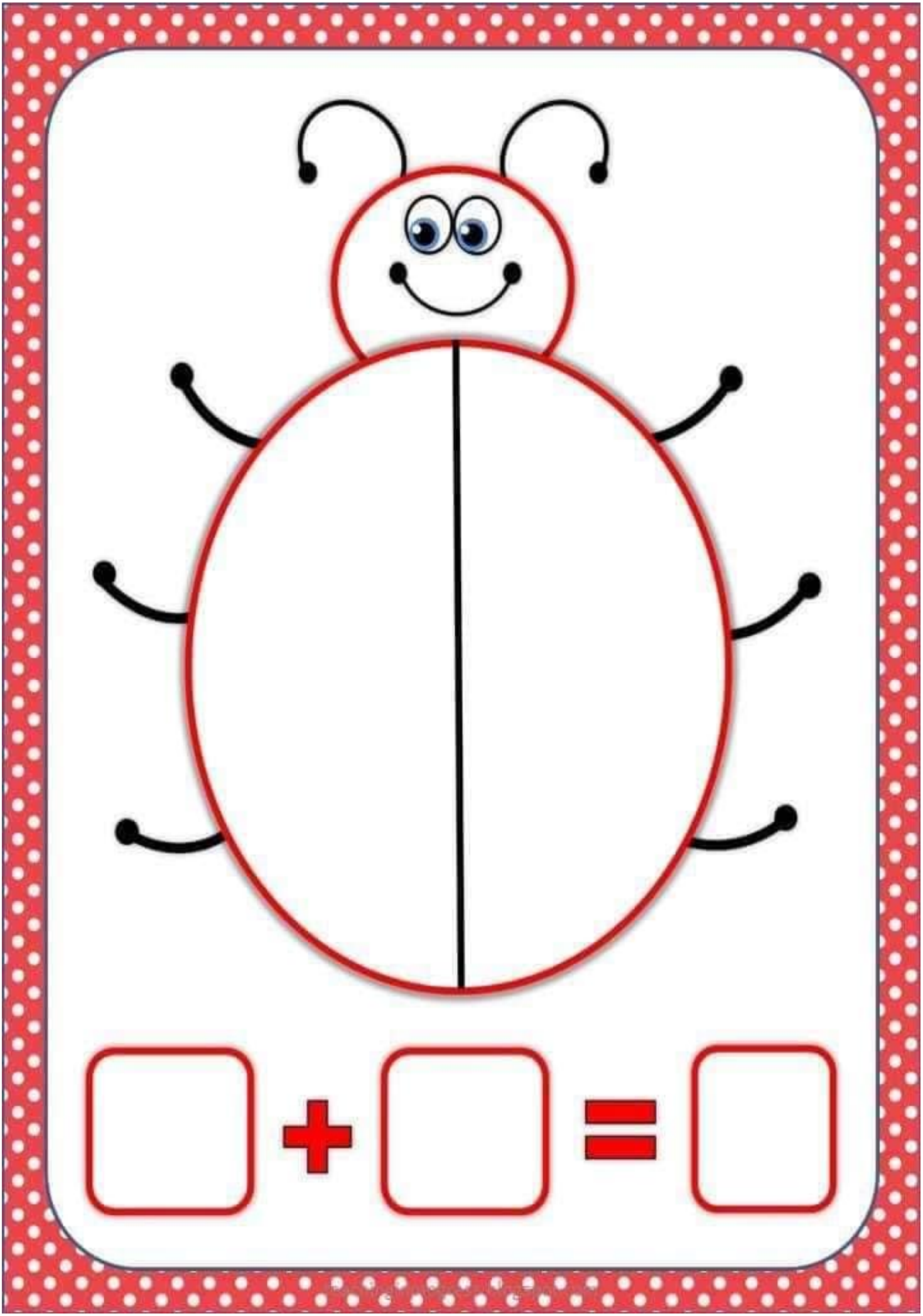

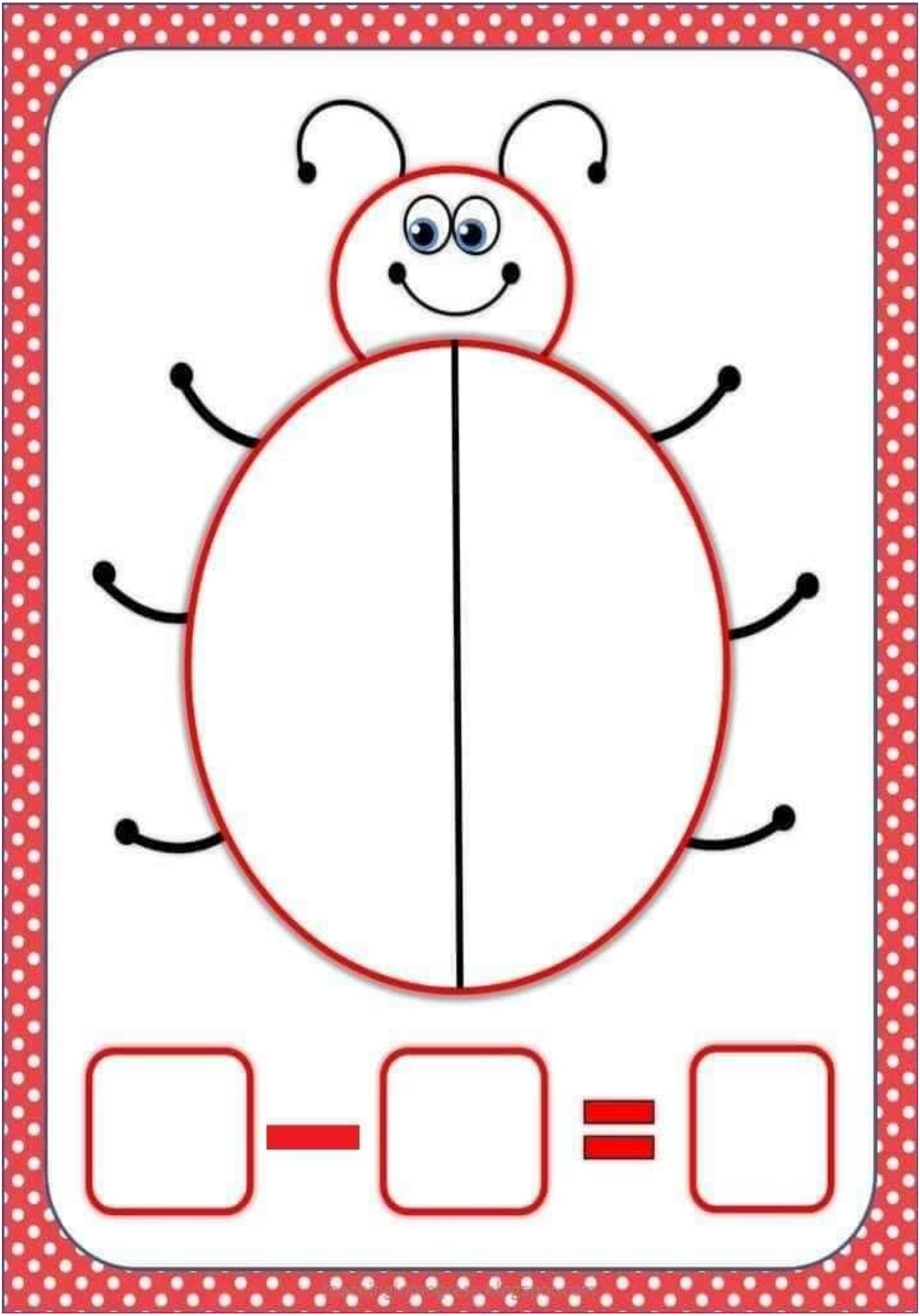